Unit 1-13

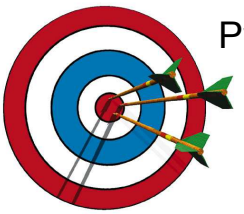

Pythagorean Theorem Day 2

Today's Learning Targets:

1.13 I can prove the Pythagorean Theorem using a visual model.

More Proving Pythagorean Theorem

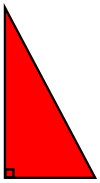

More Proving Pythagorean Theorem

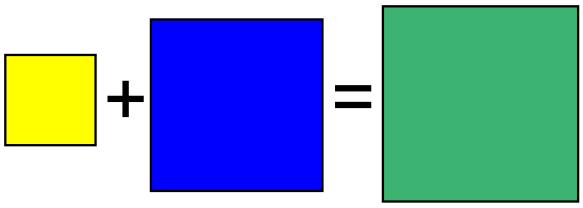

Unit 1-13

Find the lengths of the legs.

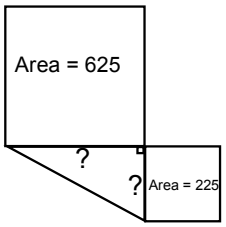

Find the missing leg.

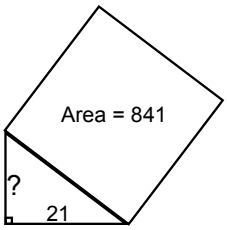

Find the length of the hypotenuse.

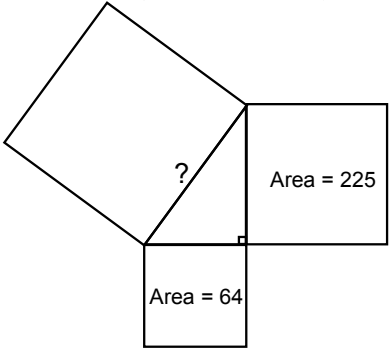